1

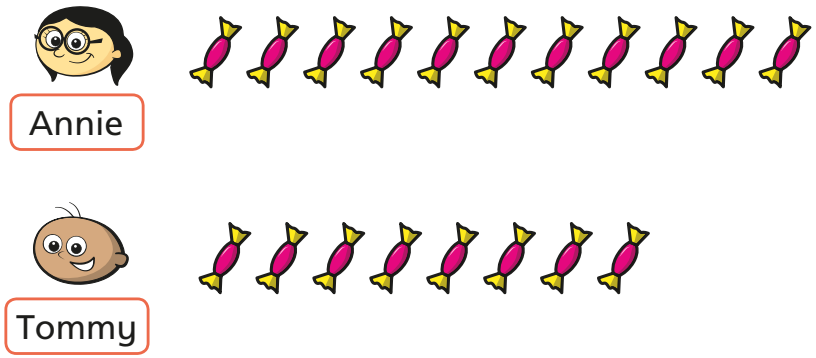

Annie and Tommy have these sweets.

a) Who has the least sweets?

Complete the sentence.

☐ is less than ☐

b) Who has the most sweets?

Complete the sentence.

☐ is more than ☐

2

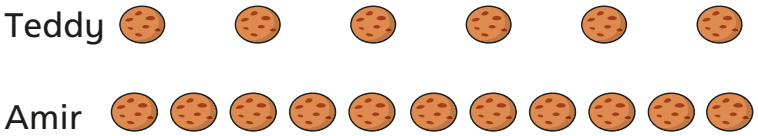

Teddy and Amir have these cookies.

Who has the most cookies?

How do you know?

Complete the sentence.

☐ is more than ☐

3

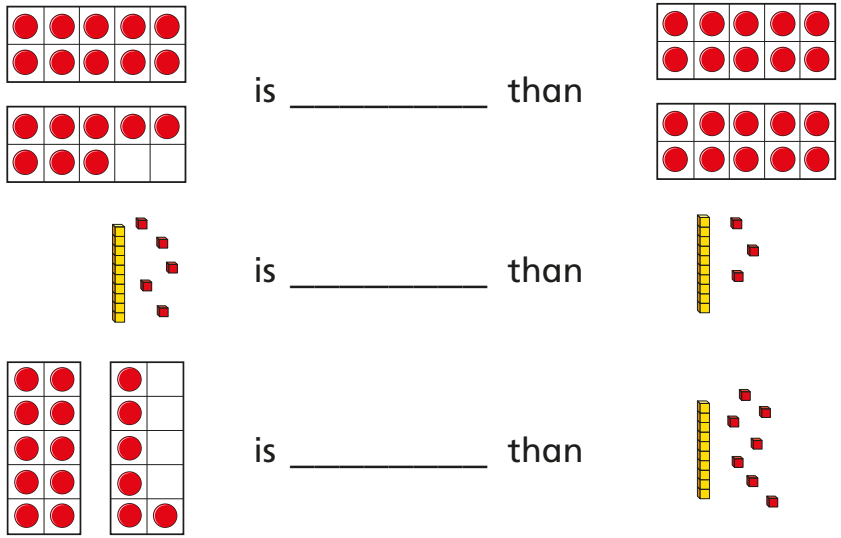

Write greater or less to complete the statements.

is _____ than

is _____ than

is _____ than

© White Rose Maths 2019

2 Teddy and Amir have these cookies.

Teddy 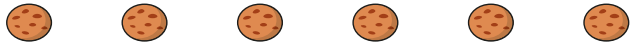

Amir 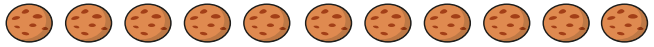

Who has the most cookies?

How do you know?

Complete the sentence.

☐ is more than ☐

3 Write greater or less to complete the statements.

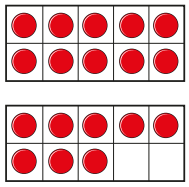

is _____ than

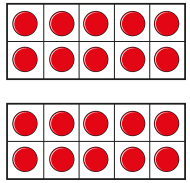

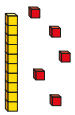

is _____ than

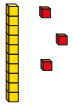

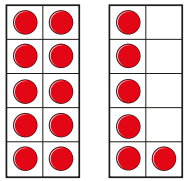

is _____ than

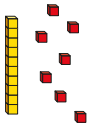

4 Draw counters to make the statement true.

a)

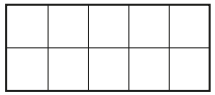

is greater than

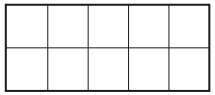

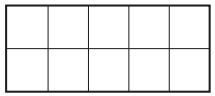

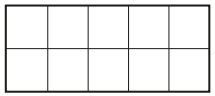

b)

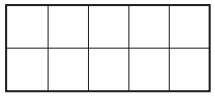

is less than

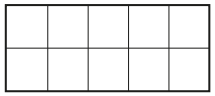

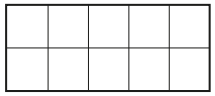

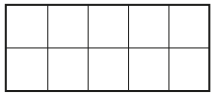

c)

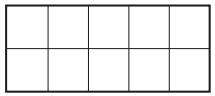

is equal to

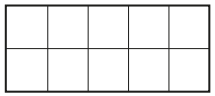

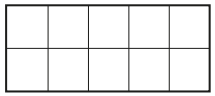

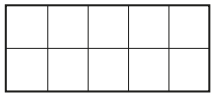

Is there more than one answer for each?

© White Rose Maths 2019